# CANADIAN MATH KANGAROO CONTEST

## 2014 Grade 1 and 2 Questions and Answers

Year 2014

# Canadian Math Kangaroo Contest
# PROBLEMS

## Part A: Each correct answer is worth 3 points

**1.** A ladybug 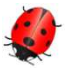 will sit on a flower that has five petals and three leaves. On which of the following flowers will the ladybug sit?

(A) 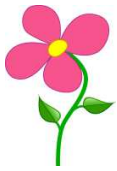 (B) 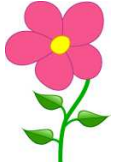 (C) 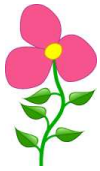 (D) 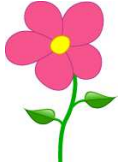 (E) 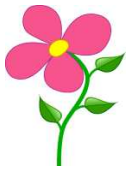

**2.**

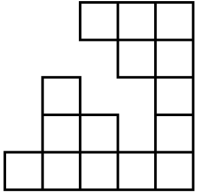

A square was made of 25 small squares, but some of these small squares were lost. How many small squares were lost?

(A) 6 (B) 7 (C) 8 (D) 10 (E) 12

**3.**

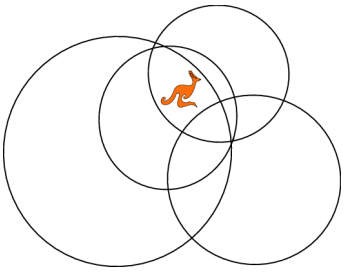

The kangaroo is inside how many circles?

(A) 1 (B) 2 (C) 3 (D) 4 (E) 5

**4.**

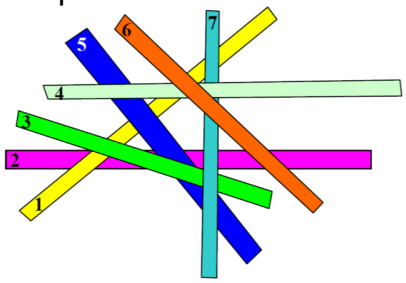

Seven sticks lie on top of each other. Stick number 2 is at the bottom. Stick number 6 is at the top. Which stick is in the middle?

(A) 1 (B) 3 (C) 4 (D) 5 (E) 7

Copyright © Canadian Math Kangaroo Contest. All rights reserved.
This material may be reproduced only with the permission of the Canadian Math Kangaroo Contest Corporation.

**5.** Alan is five years old. His sister Bethany is seven years older than him. What is the sum of their ages?
(A) 11 (B) 12 (C) 13 (D) 15 (E) 17

**6.**

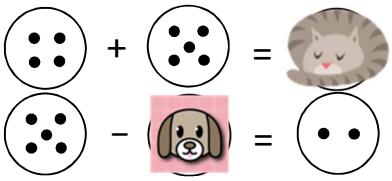

What numbers of dots are hidden behind the cat and the dog in the equations?

(A) 8 and 2 (B) 9 and 2 (C) 9 and 3 (D) 8 and 3 (E) 7 and 4

## Part B: Each correct answer is worth 4 points

**7.**

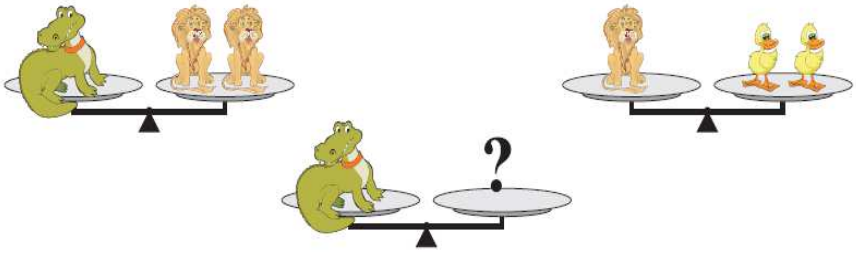

The first two scales in the picture are balanced. How many ducks are needed on the right side of the third scale, to balance with the crocodile?

(A) 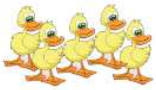 (B) 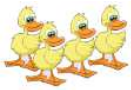 (C) 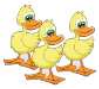 (D) 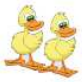 (E) 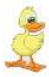

**8.** Which of the shapes below should be placed on top of the shape 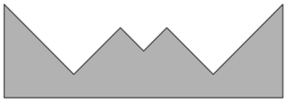 to make a rectangle?

(A) 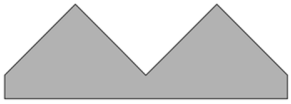 (B) 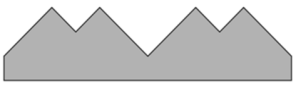 (C) 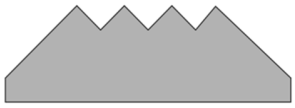

(D) 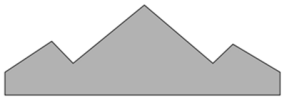 (E) 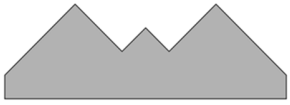

**9.** How many numbers between 10 and 31 (including 31) can be written using only the digits 1, 2 and 3? You can repeat digits.
(A) 2 (B) 4 (C) 6 (D) 7 (E) 8

Copyright © Canadian Math Kangaroo Contest. All rights reserved.
This material may be reproduced only with the permission of the Canadian Math Kangaroo Contest Corporation.

**10.**

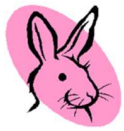

My rabbit eats only cabbage and carrots. Last week he ate either 10 carrots or 2 heads of cabbage each day. If he ate a total of 6 heads of cabbage last week, how many carrots did he eat?

(A) 20 (B) 30 (C) 34 (D) 40 (E) 50

**11.** Mary has 13 flowers, five of which are roses. The rest are tulips. Six of the flowers are white, and the remaining flowers are red. At least how many tulips are red?

(A) 1 (B) 2 (C) 3 (D) 4 (E) 5

**12.**

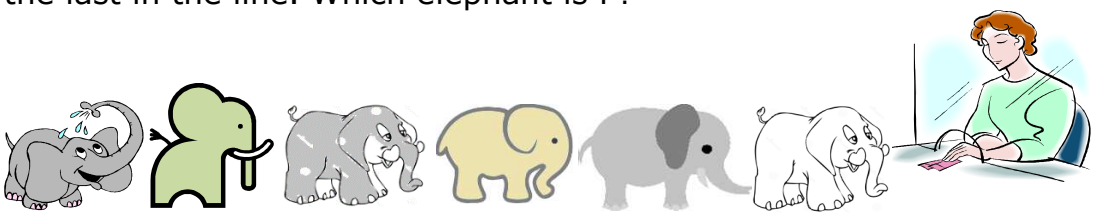

Six little elephants, A, B, C, D, E, F, are lining up to buy tickets. F is after A and before D and he is also between B and C; B is the first in the line; and E is the last in the line. Which elephant is F?

(A) the 2nd (B) the 3rd (C) the 4th (D) the 5th (E) the 6th

## Part C: Each correct answer is worth 5 points

**13.**

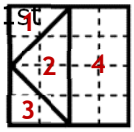

A square was cut into four parts as shown in the picture.

Which of the following shapes cannot be made with these 4 parts?

(A) 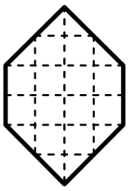 (B) 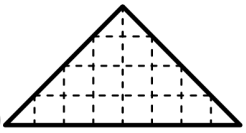 (C) 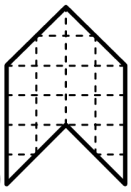 (D) 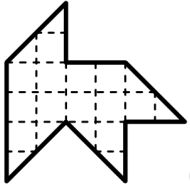 (E) 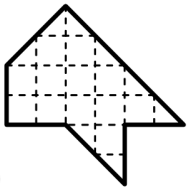

**14.**

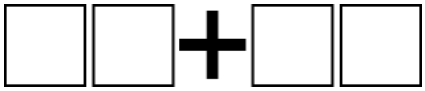

Place the digits 2, 3, 4, and 5 in the squares so that the sum is as large as possible. What is this sum?

(A) 68 (B) 77 (C) 86 (D) 95 (E) 97

Copyright © Canadian Math Kangaroo Contest. All rights reserved.
This material may be reproduced only with the permission of the Canadian Math Kangaroo Contest Corporation.

**15.**

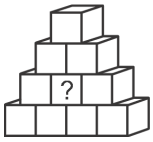

Fedya has 4 red cubes, 3 blue cubes, 2 green cubes, and 1 yellow cube. He is building a tower (see the picture) in such a way that no two cubes touching each other have the same colour. What is the colour of the cube with the question mark?

(A) red (B) blue (C) green (D) yellow (E) impossible to determine

**16.**

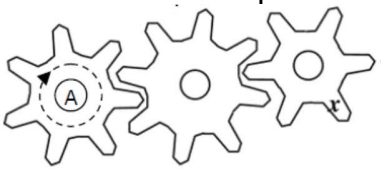

Figure 1

Gear A is about to make one complete turn in the direction shown in Figure 1.

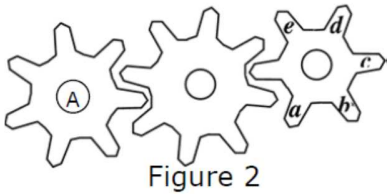

Figure 2

The piece "$x$" moved to one of the positions $a$, $b$, $c$, $d$, $e$ shown in Figure 2.

To which position did "$x$" move?

(A) $a$ (B) $b$ (C) $c$ (D) $d$ (E) $e$

**17.**

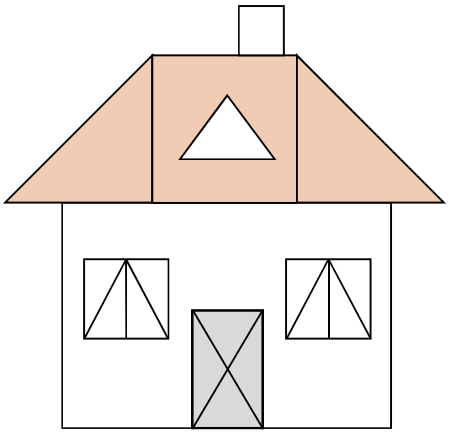

How many triangles are there in the picture?

(A) 15 (B) 17 (C) 19 (D) 21 (E) 25

**18.** John wrote the numbers 1, 2, 3, 4, 5, 6, 7, 8, 9 and 10 on a whiteboard. John then erased some of the numbers and added up the remaining ones. He got a sum of 24. At most how many numbers were left on the whiteboard?

(A) 3 (B) 4 (C) 5 (D) 6 (E) 7

Copyright © Canadian Math Kangaroo Contest. All rights reserved.
This material may be reproduced only with the permission of the Canadian Math Kangaroo Contest Corporation.

# International Contest-Game
# Math Kangaroo Canada, 2014

## Answer Key
**Grade 1-2**

| | | | | | |
|---|---|---|---|---|---|
| **1** | A **B** C D E | **7** | A **B** C D E | **13** | A B C **D** E |
| **2** | A B C **D** E | **8** | A B C D **E** | **14** | A B C **D** E |
| **3** | A B **C** D E | **9** | A B C **D** E | **15** | **A** B C D E |
| **4** | A **B** C D E | **10** | A B C **D** E | **16** | **A** B C D E |
| **5** | A B C D **E** | **11** | A **B** C D E | **17** | A B C **D** E |
| **6** | A B **C** D E | **12** | A **B** C D E | **18** | A B C **D** E |

Copyright © Canadian Math Kangaroo Contest. All rights reserved.
This material may be reproduced only with the permission of the Canadian Math Kangaroo Contest Corporation.